Key learning; to add numbers within 20.

Engage

10

Tens	Ones

Write it

Tens	Ones

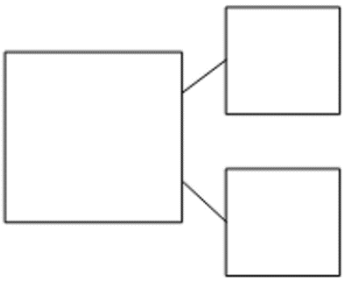

Draw it

Partition it

Independent task

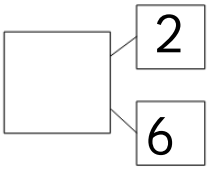

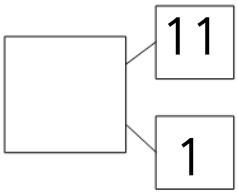

Make the parts using dienes and add together to find the whole. Then complete the part part whole models.

Write the equations in your book.

Make both the numbers using dienes and use to help you solve these equations.

11 + 6 =

5 + 15 =

12 + 5 =

13 + 7 =

4 + 14 =

8 + 10 =

Complete these equations using the part part whole models and dienes to help you.

15 + ☐ = 18

☐ + 13 = 20

16 = 13 + ☐

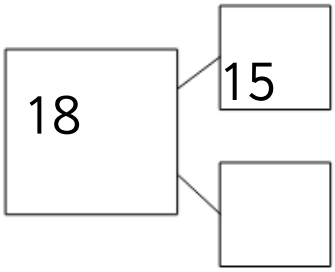

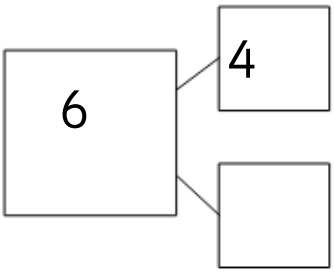

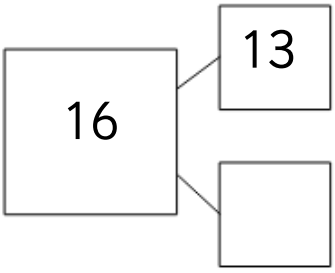

16 + 3 is the same as 3 + 16.

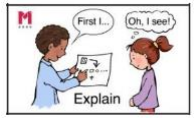

Do you agree – yes or no?

Explain your answer. You could use resources to prove it.

Circle the equation that is incorrect.

True / False

15 + 4 = 19

17 + 3 = 19

11 + 3 = 14

Explain how you know.

Deepening Task: addition using dienes.

What addition equation could you write to make the answer 18?

Answer

_____ + _____ = 18

Can you think of another equation?
Record as many as you can think of.