Lesson 2 - Key Learning: Subtract numbers within 100

Engage (max 5 mins) lesson 2

Can you draw the tens and ones for these numbers? Remember we draw lines for tens and dots for ones.

18	44	29

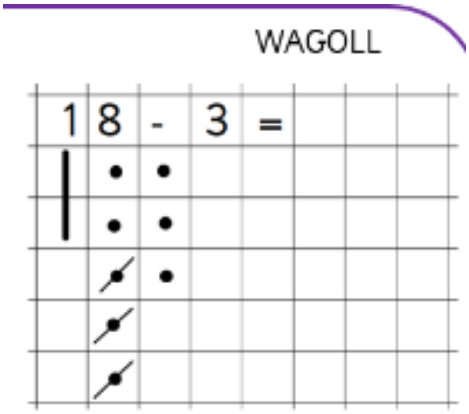

Independent task

- Write out the equation.
- Draw the tens and ones for the whole.
- Cross of one of the parts.

Can you draw the tens and ones for these equations to help you work out the answers?

Mild

- 26 – 5 =
- 35 - 4 =
- 18 - 3 =
- 15 - 5 =

Spicy

- 38 - 5 =
- 47 – 7 =
- 53 - 2 =
- 29 - 9 =
- 37 - 10=

Hot

- **58 – 6 =**
- **77 - 7 =**
- **? = 56 - 6**
- **? = 78 - 7**

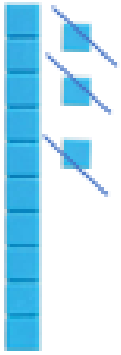

Correct the errors

13 - 2 = 10

Use a green pen to correct it, and work out the answer

True or False

16 - 6 = 11 or

17 = 20 – 3 or

18 - 2 = 20 or

Circle the answer, and use a green pen to correct

Key learning: Subtraction within 100.

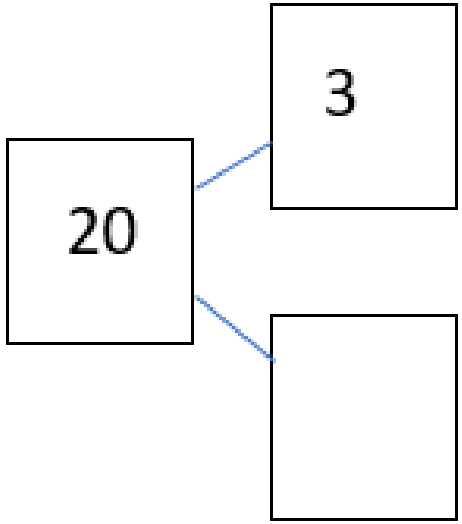

What is the missing number?

What's my number?

I start with a number.

I subtract 7 and my answer is 43.

What was my number?