Key Learning: Subtract numbers within 20 1.3.21

Context: Using dienes work completed: independently small group support 1:1

Practise and consider

Use dienes to solve these equations

15 - 5 =

19 - 3 =

12 - 1 =

18 - 4 =

Independent

Use the pictures to help you solve these equations.

13 – 2 = 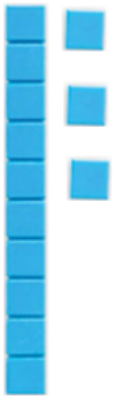	17 – 7 = 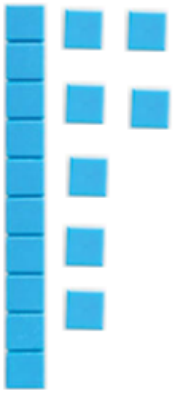
18 – 6 = 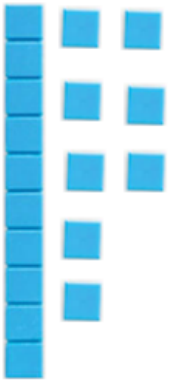	15 – 0 = 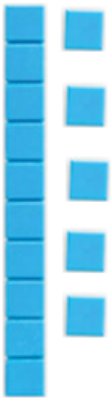
14 – 2 = 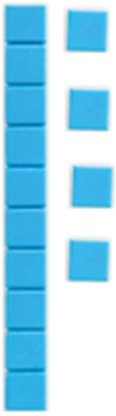	19 – 5 = 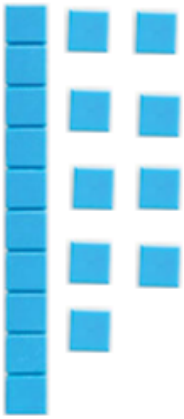

Deepening

Solve these equations by drawing the tens and ones.

Look at the WAGOLL for how to lay out in book.

16 - 2 =

12 - 1 =

19 - 7 =

15 - 5 =

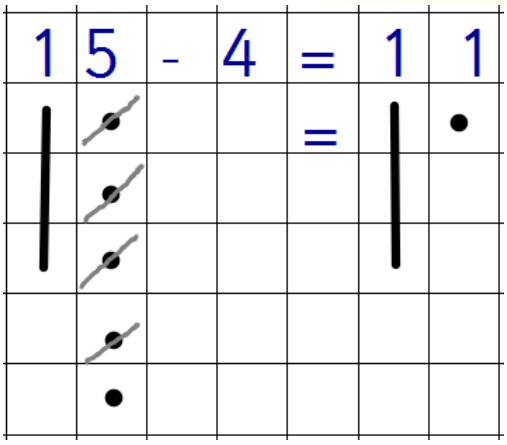

Using 1 ten and 10 ones. How many different equations can you write?